




5., Hvilken er større? Tegn rød sirkel rundt den største!



Den fineste avfallsbilen



Den fineste avfallsbilen